Maths Puzzle

Count each of the animals then add the numbers together to find the answer.

1.

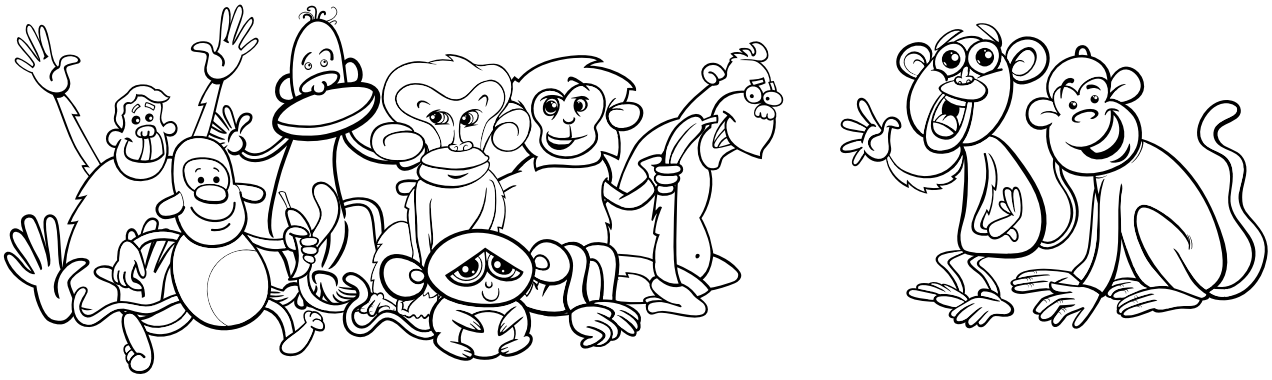

? + ? = ?

2.

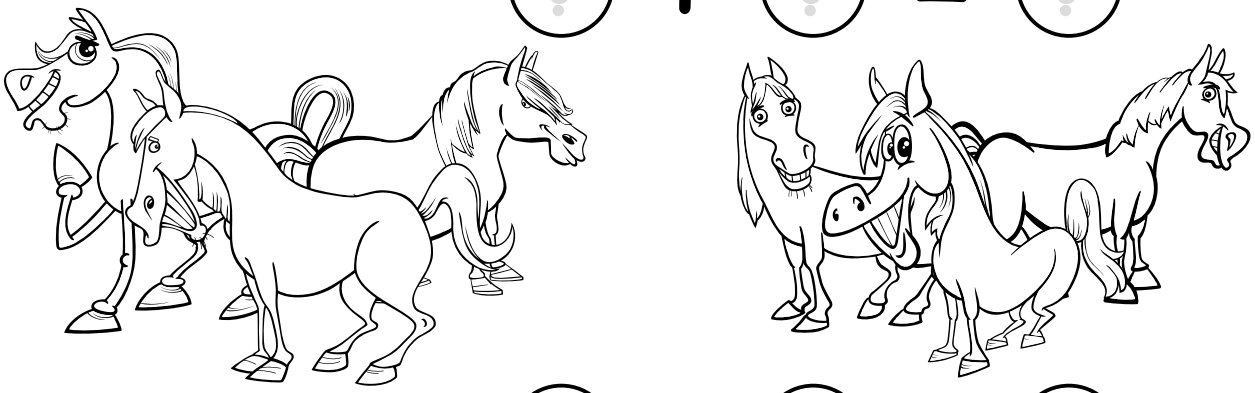

? + ? = ?

3.

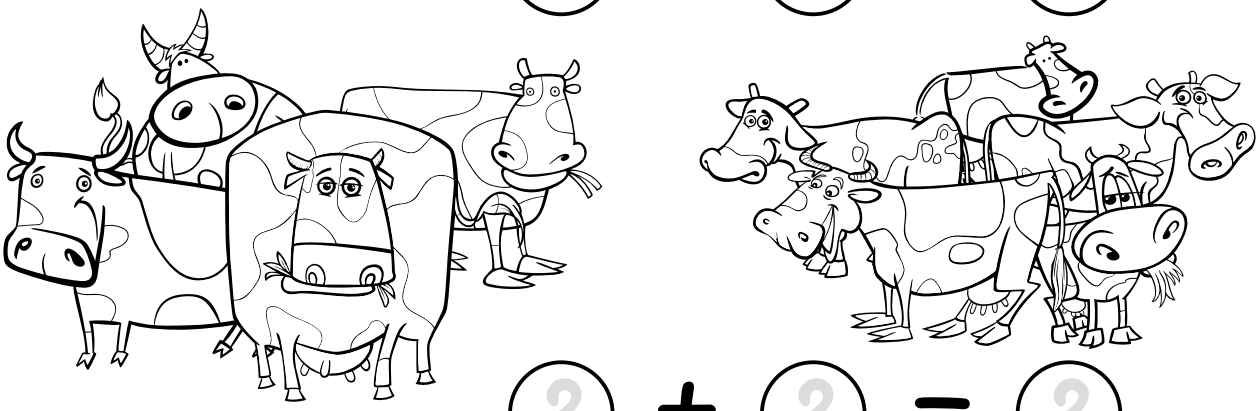

? + ? = ?

0 1 2 3 4 5 6 7 8 9 + −

10 11 12 13 14 15 16 17 18 19 20 =

1. 7 + 2 = 9
2. 3 + 3 = 6
3. 4 + 5 = 9